TSD

"EDUCATE, ELEVATE, EMPOWER"

Math Olympiad

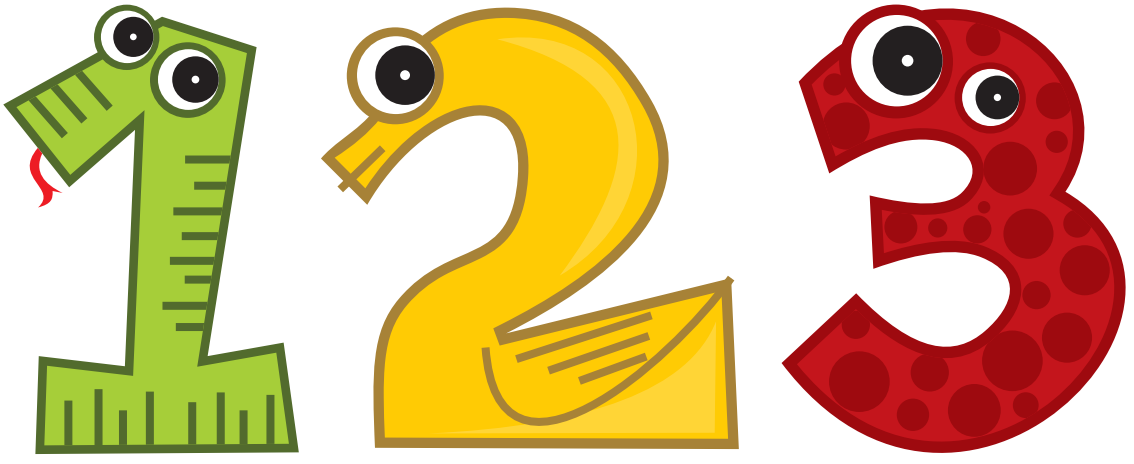

Pre-Level

Q.1

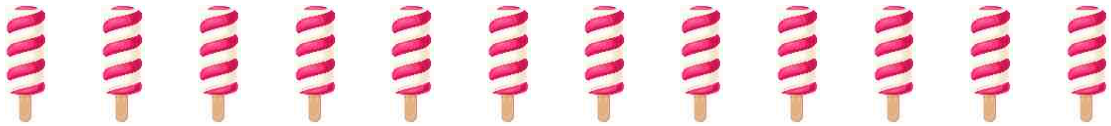

Count number of ice cream sticks.

a) 10 b) 11 c) 12 d) 8

Q.2 **What comes after 7____**

a) 5 b) 6 c) 7 d) 8

Q.3 **What comes before __6**

a) 5 b) 4 c) 3 d) 2

Q.4 **A plate containing 9 apricots**

a) 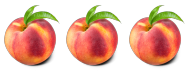

b) 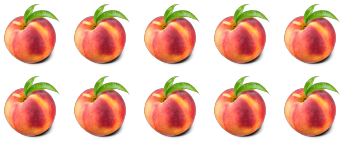

c) 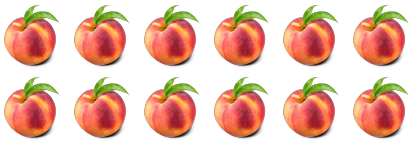

d) 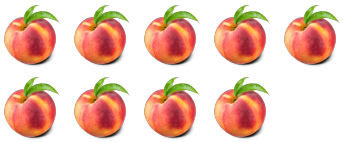

Q.5 **What comes between 5_7``**

a) 4 b) 6 c) 5 d) 3

Q.6 **Which one spells the number 8?**

a) one b) aighte c) eight d) eitge

Q.7

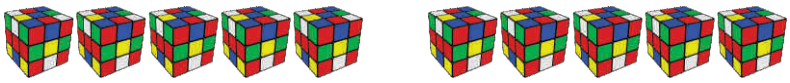

Count the blocks:
Which number is less than the number of blocks?

a) 11 b) 9 c) 12 d) 10

Q.8

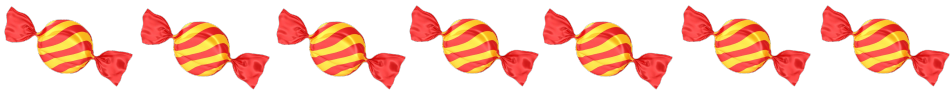

Count and write the number of candies.

a) 3 b) 7
c) 5 d) 9

Q.9

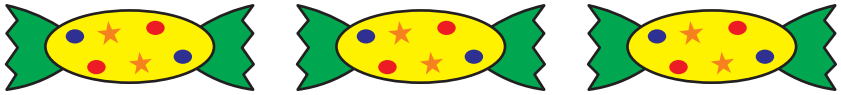

How many total stars are in the below candies?

a) 5 b) 18 c) 6 d) 12

Q.10

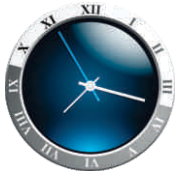

What is the shape of clock?

a) cube b) circular
c) cuboid d) triangular

Q.11 What is 1+2

a) 2 b) 4 c) 3 d) 1

Q.12

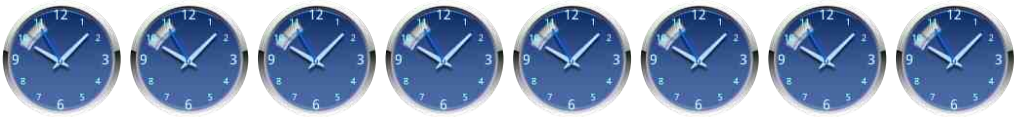

How many clocks are there?

a) 5 b) 6
c) 7 d) 8

Q.13

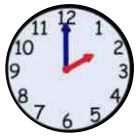

The small hand is on the

a) 2 b) 12
c) 10 d) 01

Q.14

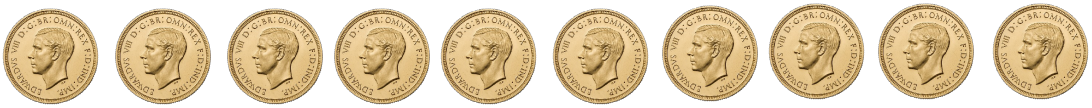

How many coins are shown below?

a) 5 b) 10 c) 15 d) 20

Q.15

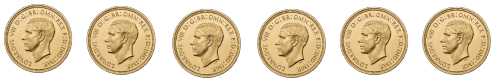

Count the coins & select which number is more than the number of coins?

a) 4 b) 5 c) 6 d) 7

Q.16 The symbol of addition is

a) - b) + c) % d) X

Q.17 **Which one is the coin of five cents?**

a) 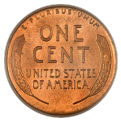

b) 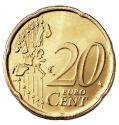

c) 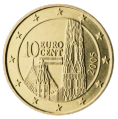

d) 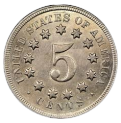

Q.18 **Count the dots on dice. What number comes next?** 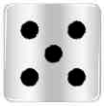

a) 5 b) 5 c) 6 d) 3

Q.19 **Count the dots on dice: What number comes before?** 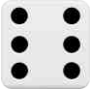

a) 5 b) 4
c) 6 d) 3

Q.20 **Which number comes in between?** 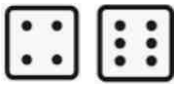

a) 3 b) 4 c) 5 d) 6

Q.21 **Choose the number eleven?**

a) 10 b) 9 c) 11 d) 12

Q.22 **How many cookies are there ?** 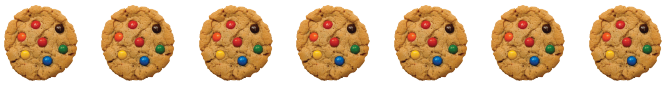

a) 6 b) 8
c) 7 d) 5

Q.23

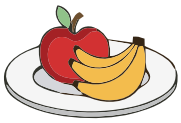

How many bananas are there in plate.

a) 1 b) 3
c) 4 d) 2

Q.24

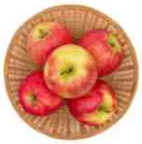

How many fruits are in the basket.

a) 2 b) 3
c) 5 d) 4

Q.25 **Count in tens: 70,80,90,___.What number comes next?**

a) 40 b) 100 c) 60 d) 50

Q.26 **Counting in tens : ____, 20,30,40. What number comes before 20?**

a) 50 b) 60 c) 10 d) zero

Q.27 **What number comes next. 11, 12, 13, 14, 15, _____?**

a) 17 b) 15 c) 16 d) 18

Q.28

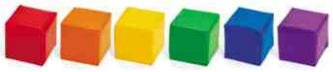

How many blocks?

a) 4 b) 6 c) 7 d) 5

Q.29 **Which number is less than 5?**

a) 9 b) 3 c) 6 d) 5

Q.30 **Which spells the number 3 correctly?**

a) thre b) there c) three d) thrre

Q.31 **Which number is greatest?**

a) 7 b) 9 c) 6 d) 3

Q.32

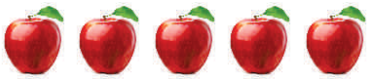

How many apples are there?

a) 5 b) 6
c) 8 d) 10

Q.33

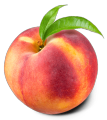

Which is the correct spell?

a) peech b) pieach
c) peach d) peeche

Q.34 **Which number is greatest?**

a) 6 b) 7 c) 9 d) 10

Q.35

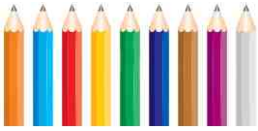

How many pencils are there in this picture?

a) 9 b) 10
c) 8 d) 12

Q.36

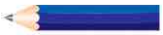

What is the colour of pencil?

a) red b) pink
c) green d) blue

Q.37

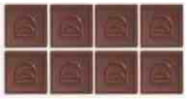

How many squares?

a) 10 b) 6
c) 8 d) 9

Q.38

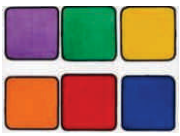

Count the blocks and write the next two numbers

a) 3,4 b) 5,6
c) 6,7 d) 7,8

Q.39 What is 10-5?

a) 6 b) 5 c) 4 d) 3

Q.40 Which cube has more dots?

a) 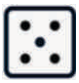 b) 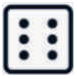

c) 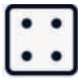 d) 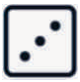

Q.41 Choose the lowest number?

a) 0 b) 1 c) 2 d) 3

Q.42

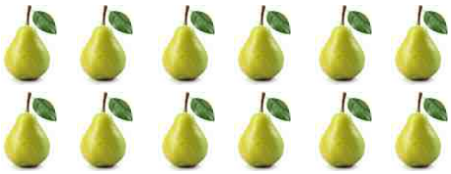

How many pears are in this picture?

a) 12 b) 10

c) 11 d) 13

Q.43 Pick the fruit that has red color?

a) 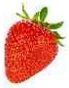 b) 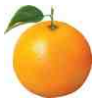

c) 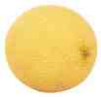 d) 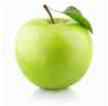

Q.44

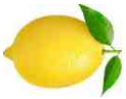

What is colour of lemon?

a) peach b) yellow

c) orange d) green

Q.45 Pick the option that has less number of lemons?

a) 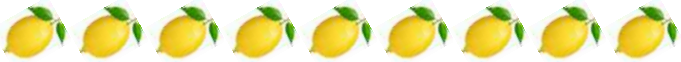

b) 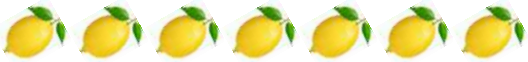

c) 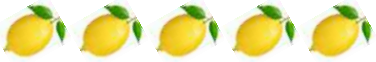

d) 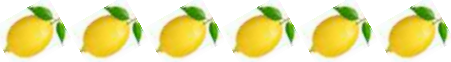

Q.46 Count forward.13,14,____which number comes next?

a) 11 b) 12 c) 13 d) 15

Q.47 Which equals 18?

a) 8 tens and 8 ones b) 8 tens and 1 ones

c) 1 tens and 1 ones d) 1 tens and 8 ones

Q.48 Which group shows the same number?

a) 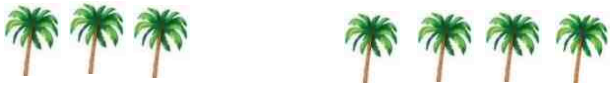

b) 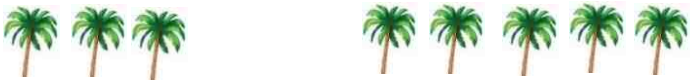

c) 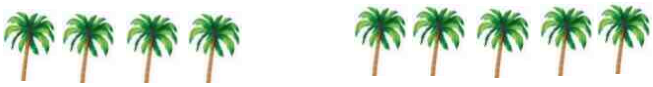

d) 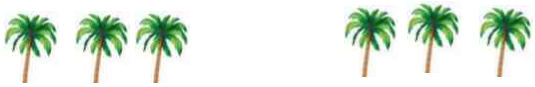

Q.49 3 +_____= 3

a) 0 b) 1 c) 2 d) 3

Q.50 5 + 4 =_____

a) 7 b) 4 c) 9 d) 3

Q.51 Which number is less?

a) 8 b) 7 c) 5 d) 1

Q.52 What is missing number 41,42,43,____,45

a) 34 b) 36 c) 44 d) 46

Q.53 How many sides does a triangle have?

a) 3 b) 4 c) 5 d) 6

Q.54 Which shows less than 5?

a) 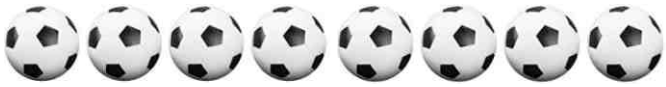

b) 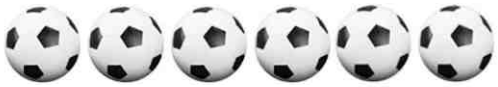

c) 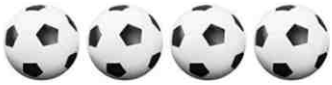

d) 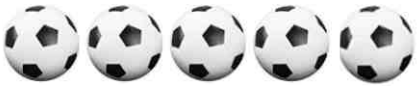

Q.55 Which shows more than 4?

a) 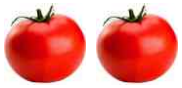

b) 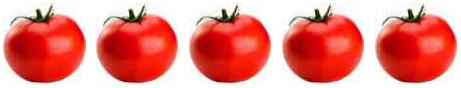

c) 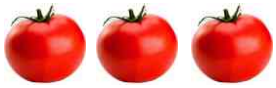

d) 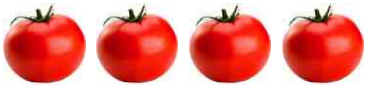

Q.56

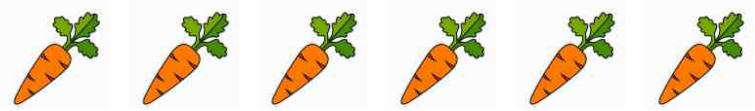

Count the carrots & chose the correct options.

a) 4 b) 7 c) 6 d) 8

Q.57

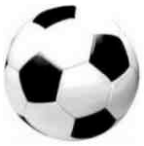

Name the solid figure.

a) cylinder b) cone
c) cube d) sphere

Q.58 **5 + 6 = ____**

a) 8 b) 9 c) 10 d) 11

Q.59 **Which equals 19?**

a) 9 tens and 1 one b) 1 ten and 9 ones
c) 9 tens and 9 ones d) 1 ten and 1 one

Q.60 **Starting with 13, which counts come up?**

a) 13,15,14 b) 13,14,15
c) 13,12,11 d) 13,16,15

Q.61 **How many sides does a rectangle have?**

a) 5 b) 4 c) 2 d) 3

Q.62 **What number is missing?**

_____,90,91,92

a) 86 b) 87 c) 88 d) 89

Q.63 **Which shows the numbers ordered from lowest to greatest?**

a) 16,15,14,13 b) 14,16,15,12
c) 13,14,15,16 d) 11,13,16,15

Q.64 **What number shows this word in digits, ten**

a) 0 b) 1 c) 10 d) 5

Q.65 **What comes before twelve?**

a) nine b) eleven c) eight d) ten

Q.66 **What comes after fifteen?**

a) twelve b) thirteen c) fourteen d) sixteen

Q.67 **What comes between nine and eleven?**

a) seven b) eight c) ten d) nine

Q.68 **Which of the following is a zero?**

a) 5 b) 8 c) 0 d) 4

Q.69 **1 tens +1 ones=**

a) 10 b) 11 c) 12 d) 13

Q.70 **Choose the option which is equal to 2?**

a) 0+1 b) 0+3 c) 0+4 d) 0+2

Q.71 **Count by tens. 20,30,40,50,____What number comes next?**

a) 10 b) 60 c) 70 d) 80

Q.72 **If you have two apples and your mom gives you another apple, how many apples do you have now?**

a) 4 b) 3 c) 1 d) none of these

Q.73 **How many straight sides does a circle has?**

a) 0 b) 1 c) 2 d) 3

Q.74 **Which shows 3?**

a) 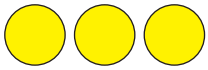

b) 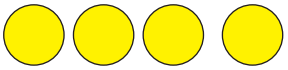

c) 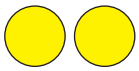

d) 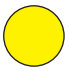

Q.75 **Which is bigger object?**

a) 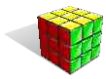

b) 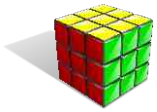

c) 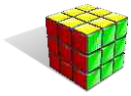

d) 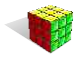

Q.76 **Which is smaller object?**

a) 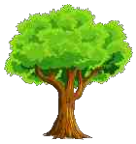

b) 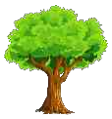

c) 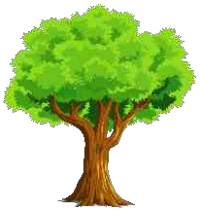

d) 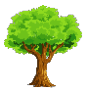

Q.77 **8 - 3 = ____**

a) 4 b) 3 c) 5 d) 6

Q.78 Which adds to the same as 5 + 5?

a) 0 + 8 b) 1 + 8 c) 3 + 6 d) 2 + 8

Q.79 Which counts forward? 5,___,___,___.

a) 5,6,7 b) 6,7,8 c) 8,9,10 d) 10,11,12

Q.80 Which shape is made of 12 small squares?

a) 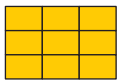

b) 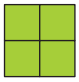

c) 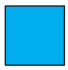

d) 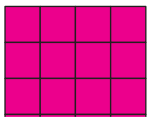

Q.81 2 is less than 7

a) true b) false c) none of these d) all of these

Q.82 How do you write "0" in word form?

a) one b) two c) four d) zero

Q.83 There are 6 kids in the bus. Then the bus driver picked up 3 more kids. How many kids are in the bus now?

a) 10 kids b) 7 kids c) 9 kids d) 4 kids

Q.84 Mr. Arshman makes 5 burgers. His family eats 4 of the burgers . How many burgers are left?

a) 1 b) 3 c) 7 d) 9

Q.85

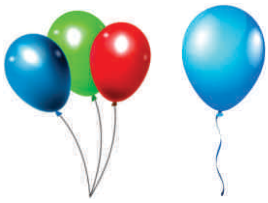

Yousaf has 4 balloons.1 balloon floats away. How many balloons does Yousaf have left?

a) 2 b) 3

c) 4 d) 5

Q.86

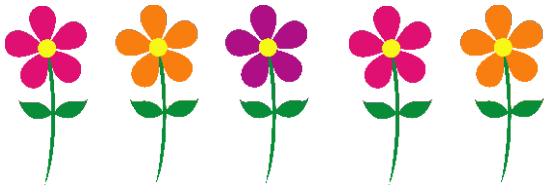

How many flowers are there in this picture?

a) 4 b) 5 c) 6 d) 7

Q.87 Which shape having three sides?

a) rectangle b) triangle c) circle d) sphere

Q.88 A shape having pairs of equal sides with 4 equal angles is called.

a) square b) triangle c) rectangle d) circle

Q.89 A rectangle has _____straight sides.

a) 2 b) 3 c) 4 d) 6

Q.90

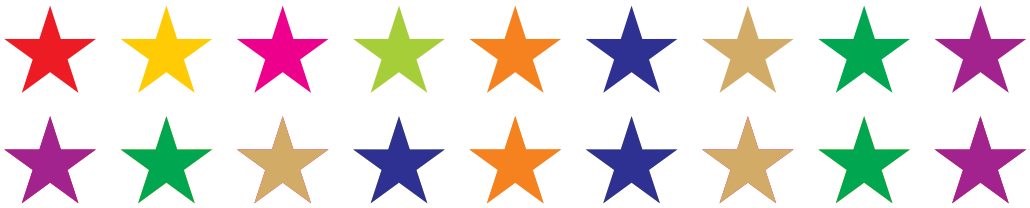

How many stars are there?

a) 16 b) 18 c) 19 d) 20

Q.91

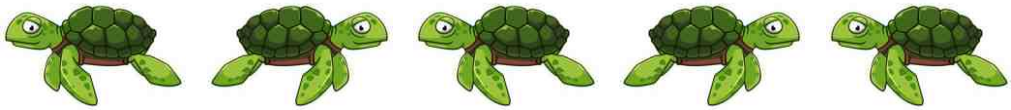

How many turtles are there?

a) 3 b) 4 c) 5 d) 6

Q.92

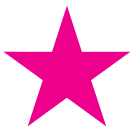

How many corners does a star have?

a) 4 b) 6
c) 7 d) 5

Q.93 Choose the correct symbol. 7 __ 9

a) less than b) bigger than
c) equal to d) less than / equal

Q.94 Which one is the sign of equal?

a) + b) - c) x d) =

Q.95 Which one is the sign of greater?

a) < b) & c) > d) =

Q.96

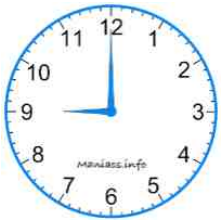

What is time in the clock?

a) 8:00 b) 7:00

c) 9:00 d) 10:00

Q.97

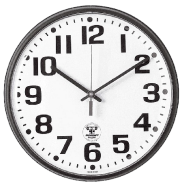

The minute hand is at _____.

a) 0 b) 1

c) 2 d) 3

Q.98 How many minutes in one hour?

a) 40 b) 50 c) 70 d) 60

Q.99 How many hours in one day?

a) 12 b) 20 c) 18 d) 24

Q.100 How many days are there in a week?

a) 6 b) 7 c) 8 d) 9

Q.101 Which number word comes before ten?

a) eight b) seven c) nine d) six

Q.102 Which number is the 5 fewer than 10?

a) 3 b) 5 c) 7 d) 9

Q.103 Which number is 6 more than 5?

a) 7 b) 9 c) 11 d) 13

Q.104

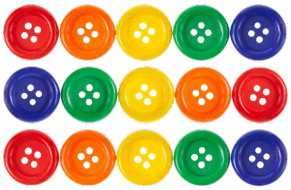

Count the red buttons?

a) 3 b) 5

c) 7 d) 8

Q.105

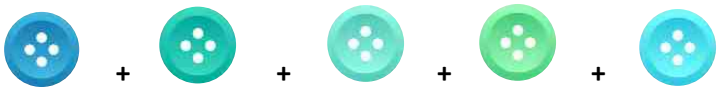

+ + + + = _____ buttons

a) 4 b) 5 c) 6 d) 7

Q.106 Which animal is heavier?

a) 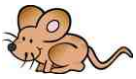

b) 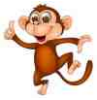

c) 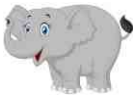

d) 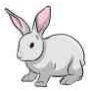

Q.107

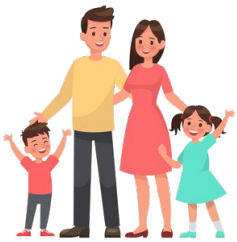

Count the numbers of family members and circle the correct number?

a) 1

b) 4

c) 3

d) 2

Q.108

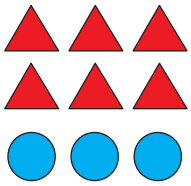

How many triangles are there?

a) 4

b) 5

c) 6

d) 7

Q.109

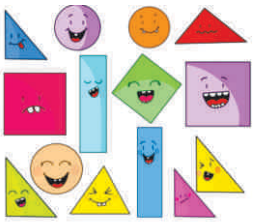

How many squares are there?

a) 3

b) 8

c) 2

d) 5

Q.110

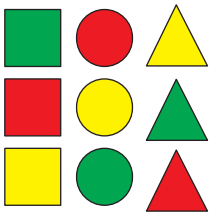

How many circles are there in the picture?

a) 9

b) 6

c) 3

d) 4

Q.111 Which image is tall?

a) 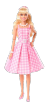

b) 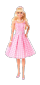

c) 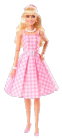

d) 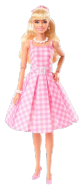

GRADE PRE-LEVEL (MATHS)

Answer Sheet

	A	B	C	D
1	Ⓐ	Ⓑ	●	Ⓓ
2	Ⓐ	Ⓑ	Ⓒ	●
3	●	Ⓑ	Ⓒ	Ⓓ
4	Ⓐ	Ⓑ	Ⓒ	●
5	Ⓐ	●	Ⓒ	Ⓓ
6	Ⓐ	Ⓑ	●	Ⓓ
7	Ⓐ	●	Ⓒ	Ⓓ
8	Ⓐ	●	Ⓒ	Ⓓ
9	Ⓐ	Ⓑ	●	Ⓓ
10	Ⓐ	●	Ⓒ	Ⓓ
11	Ⓐ	Ⓑ	●	Ⓓ
12	Ⓐ	Ⓑ	Ⓒ	●
13	●	Ⓑ	Ⓒ	Ⓓ
14	Ⓐ	●	Ⓒ	Ⓓ
15	Ⓐ	Ⓑ	Ⓒ	●
16	Ⓐ	●	Ⓒ	Ⓓ
17	Ⓐ	Ⓑ	Ⓒ	●
18	Ⓐ	Ⓑ	●	Ⓓ
19	●	Ⓑ	Ⓒ	Ⓓ
20	Ⓐ	Ⓑ	●	Ⓓ
21	Ⓐ	Ⓑ	●	Ⓓ
22	Ⓐ	Ⓑ	●	Ⓓ
23	Ⓐ	●	Ⓒ	Ⓓ
24	Ⓐ	Ⓑ	●	Ⓓ
25	Ⓐ	●	Ⓒ	Ⓓ
26	Ⓐ	Ⓑ	●	Ⓓ
27	Ⓐ	Ⓑ	●	Ⓓ
28	Ⓐ	●	Ⓒ	Ⓓ
29	Ⓐ	●	Ⓒ	Ⓓ
30	Ⓐ	Ⓑ	●	Ⓓ
31	Ⓐ	●	Ⓒ	Ⓓ
32	●	Ⓑ	Ⓒ	Ⓓ
33	Ⓐ	Ⓑ	●	Ⓓ
34	Ⓐ	Ⓑ	Ⓒ	●
35	●	Ⓑ	Ⓒ	Ⓓ
36	Ⓐ	Ⓑ	Ⓒ	●
37	Ⓐ	Ⓑ	●	Ⓓ
38	Ⓐ	Ⓑ	Ⓒ	●
39	Ⓐ	●	Ⓒ	Ⓓ
40	Ⓐ	●	Ⓒ	Ⓓ
41	●	Ⓑ	Ⓒ	Ⓓ
42	●	Ⓑ	Ⓒ	Ⓓ
43	●	Ⓑ	Ⓒ	Ⓓ
44	Ⓐ	●	Ⓒ	Ⓓ
45	Ⓐ	Ⓑ	●	Ⓓ
46	Ⓐ	Ⓑ	Ⓒ	●
47	Ⓐ	Ⓑ	Ⓒ	●
48	Ⓐ	Ⓑ	Ⓒ	●
49	●	Ⓑ	Ⓒ	Ⓓ
50	Ⓐ	Ⓑ	●	Ⓓ
51	Ⓐ	Ⓑ	Ⓒ	●
52	Ⓐ	Ⓑ	●	Ⓓ
53	●	Ⓑ	Ⓒ	Ⓓ
54	Ⓐ	Ⓑ	●	Ⓓ
55	Ⓐ	●	Ⓒ	Ⓓ
56	Ⓐ	Ⓑ	●	Ⓓ
57	Ⓐ	Ⓑ	Ⓒ	●
58	Ⓐ	Ⓑ	Ⓒ	●
59	Ⓐ	●	Ⓒ	Ⓓ
60	Ⓐ	●	Ⓒ	Ⓓ
61	Ⓐ	●	Ⓒ	Ⓓ
62	Ⓐ	Ⓑ	Ⓒ	●
63	Ⓐ	Ⓑ	●	Ⓓ
64	Ⓐ	Ⓑ	●	Ⓓ
65	Ⓐ	●	Ⓒ	Ⓓ
66	Ⓐ	Ⓑ	Ⓒ	●
67	Ⓐ	Ⓑ	●	Ⓓ
68	Ⓐ	Ⓑ	●	Ⓓ
69	Ⓐ	●	Ⓒ	Ⓓ
70	Ⓐ	Ⓑ	Ⓒ	●
71	Ⓐ	●	Ⓒ	Ⓓ
72	Ⓐ	●	Ⓒ	Ⓓ
73	●	Ⓑ	Ⓒ	Ⓓ
74	●	Ⓑ	Ⓒ	Ⓓ
75	Ⓐ	●	Ⓒ	Ⓓ
76	Ⓐ	Ⓑ	Ⓒ	●
77	Ⓐ	Ⓑ	●	Ⓓ
78	Ⓐ	Ⓑ	Ⓒ	●
79	Ⓐ	●	Ⓒ	Ⓓ
80	Ⓐ	Ⓑ	Ⓒ	●
81	●	Ⓑ	Ⓒ	Ⓓ
82	Ⓐ	Ⓑ	Ⓒ	●
83	Ⓐ	Ⓑ	●	Ⓓ
84	●	Ⓑ	Ⓒ	Ⓓ
85	Ⓐ	●	Ⓒ	Ⓓ
86	Ⓐ	●	Ⓒ	Ⓓ
87	Ⓐ	●	Ⓒ	Ⓓ
88	●	Ⓑ	Ⓒ	Ⓓ
89	Ⓐ	Ⓑ	●	Ⓓ
90	Ⓐ	●	Ⓒ	Ⓓ
91	Ⓐ	Ⓑ	●	Ⓓ
92	Ⓐ	Ⓑ	Ⓒ	●
93	●	Ⓑ	Ⓒ	Ⓓ
94	Ⓐ	Ⓑ	Ⓒ	●
95	Ⓐ	Ⓑ	●	Ⓓ
96	Ⓐ	Ⓑ	●	Ⓓ
97	Ⓐ	Ⓑ	●	Ⓓ
98	Ⓐ	Ⓑ	Ⓒ	●
99	Ⓐ	Ⓑ	Ⓒ	●
100	Ⓐ	●	Ⓒ	Ⓓ
101	Ⓐ	Ⓑ	●	Ⓓ
102	Ⓐ	●	Ⓒ	Ⓓ
103	Ⓐ	Ⓑ	●	Ⓓ
104	●	Ⓑ	Ⓒ	Ⓓ
105	Ⓐ	●	Ⓒ	Ⓓ
106	Ⓐ	Ⓑ	●	Ⓓ
107	Ⓐ	●	Ⓒ	Ⓓ
108	Ⓐ	Ⓑ	●	Ⓓ
109	●	Ⓑ	Ⓒ	Ⓓ
110	Ⓐ	Ⓑ	●	Ⓓ
111	Ⓐ	Ⓑ	Ⓒ	●

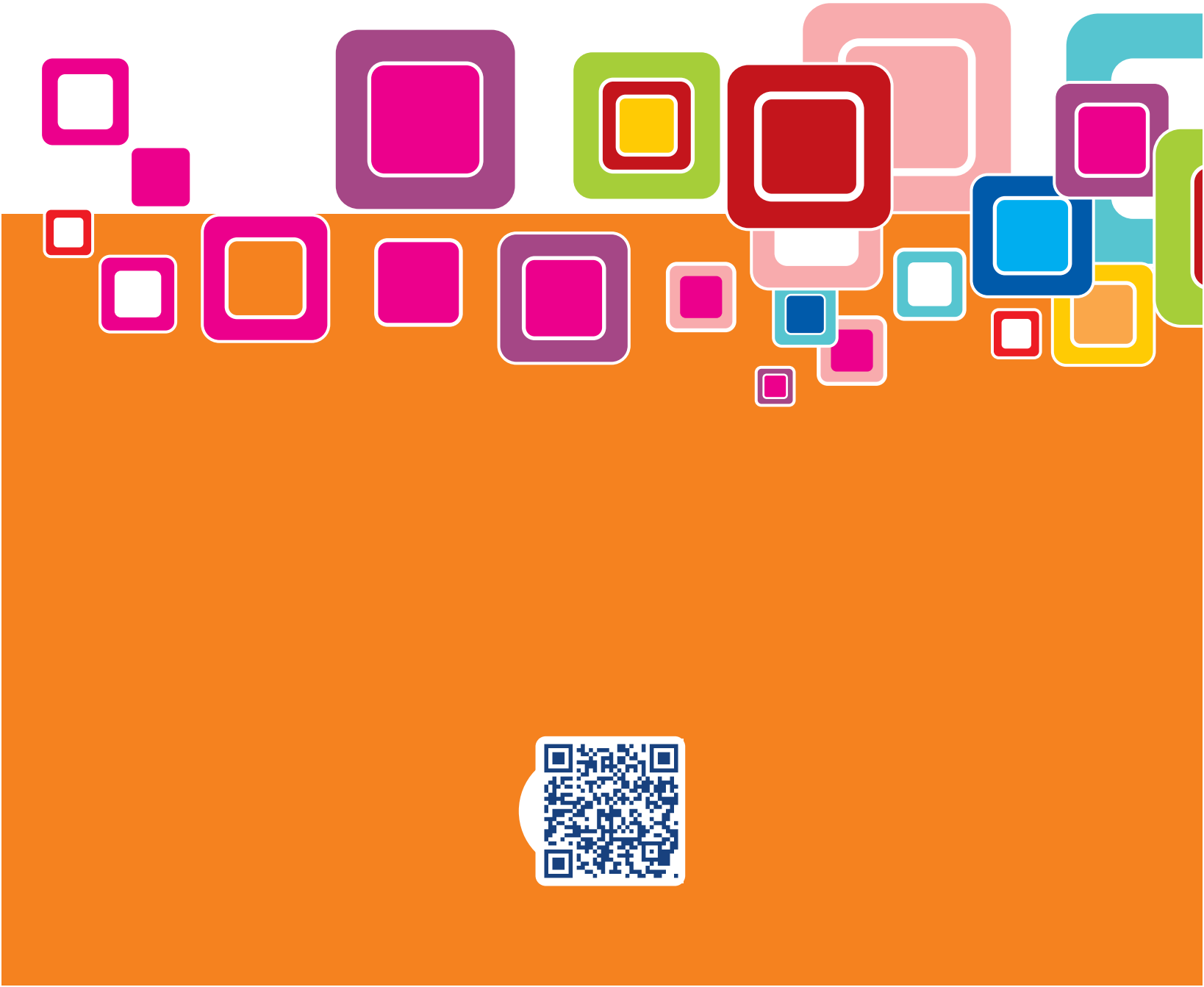