TSD

"EDUCATE, ELEVATE, EMPOWER"

QUIZ

SCIENCE

2023-24

G-I

1 What do you use to see things?

a) Hands

✓ b) Eyes

c) Nose

2 Which body organ helps us to hear sounds?

✓ a) Ears

b) Mouth

c) Hair

3 What do you use to smell things?

a) Eyes

b) Ears

✓ c) Nose

4 Which part of body helps you to eat food?

✓ a) Mouth

b) Feet

c) Ears

5 What is the part of your body that helps you to walk?

a) Hands

✓ b) Feet

c) Head

6 What do you use to write or draw?

a) Mouth

b) Eyes

✓ c) Hands

7 Which part of body helps you to run fast?

a) Eyes

✓ b) Legs

c) Ears

8 What is the part of your body that covers your head?

a) Hands

✓ b) Hair

c) Feet

9 What should we do before eating food?

a) Do not wash hands 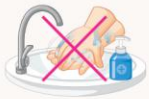

✓ b) Wash hands 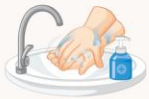

10 What do you use to touch and feel things?

✓ a) Skin 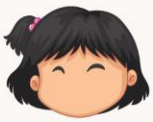

b) Eyes 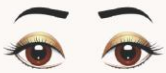

c) Ears 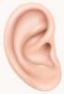

11 What do we wear when it's very cold outside?

a) Swimsuit 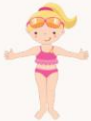

✓ b) Coat 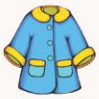

c) Shorts 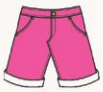

12 What do a boy wear when it's hot and sunny?

a) Scarf 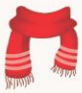

✓ b) Hat 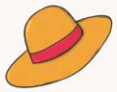

c) Coat 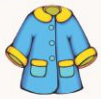

13 What do we eat when it's cold to keep us warm?

a) Ice cream 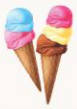

✓ b) Soup 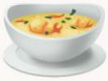

c) Watermelon 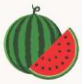

14 What do we wear when it's raining outside?

✓ a) Umbrella 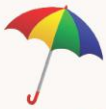

b) Sandals 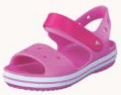

c) Gloves 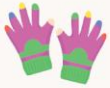

15 What do we eat to stay healthy and strong?

a) Junk food 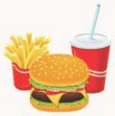

✓ b) Fruits and vegetables 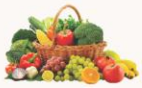

c) Candy 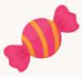

16 What do we use to write on paper?

✓ a) Pencil 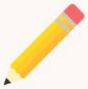

b) Apple 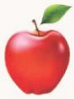

c) Shoe 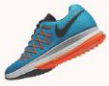

17 **Which one is used for brushing teeth?**

✓ a) Toothbrush 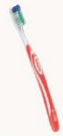

b) Banana 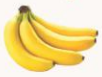

c) Chair 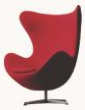

18 **What do we wear on our feet?**

✓ a) Socks 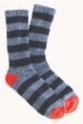

b) Pillow 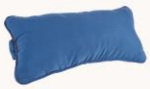

c) Shirt 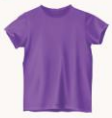

19 **Which of the following is living thing?**

✓ a) Spider 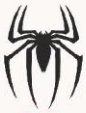

b) Book 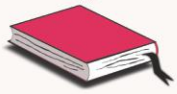

c) Car 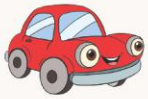

20 **What do we call the bright, hot ball in the sky that gives us light during the day?**

a) Moon 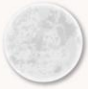

✓ b) Sun 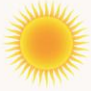

c) Star 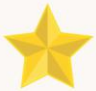

21 **What is a special thing that sticks to magnets?**

a) Ice cream 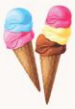

✓ b) Iron 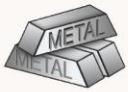

c) Feather 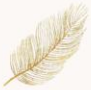

22 **Can a magnet stick to an iron car?**

✓ a) Yes

b) No

23 **What are the ends of a magnet called?**

a) Tips

✓ b) Poles

c) Sticks

24 **If you break a magnet, do you get two magnets or just one?**

✓ a) Two magnets

b) Just one

25 **Which way does the North Pole of a magnet point?**

✓ a) To the North

b) To the South

26 **The material that attracts iron is _____.**

✓ a) Magnet

b) Paper

c) Glass

27 **Crescent is a new moon. It is _____ in size.**

✓ a) Small

b) Medium

c) Large

28 **Why do living things need shelter?**

a) To watch TV

✓ b) To stay safe and protected

c) To collect toys

29 **What is one of the basic needs of living things?**

a) Toys 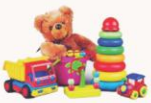

✓ b) Food 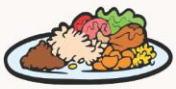

c) Rocks 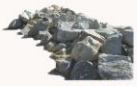

30 **Who is the creator of all living things?**

a) Human

✓ b) Allah

c) Both

31 **Living things can _____.**

✓ a) Grow

b) Cannot grow

c) Both

32 **All living things need _____ to breathe.**

a) Water

✓ b) Air

c) Gas

33 Plants also need air, water and _____to grow.

a) Chair 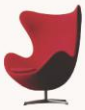

✓ b) Soil 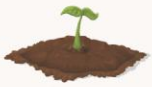

c) Light 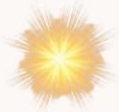

34 Water and _____are basic needs of animals and humans.

✓ a) Food 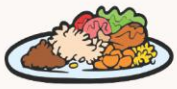

b) Wood 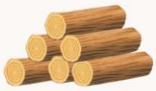

c) Plastic 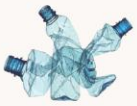

35 Fish can _____in water.

a) Run

✓ b) Swim

c) Fly

36 Which animal can walk on land.

✓ a) Lion 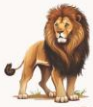

b) Goat 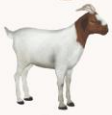

c) Both 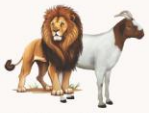

37 Which one is pet animal?

a) Lion 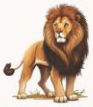

b) Giraffe 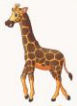

✓ c) Cat 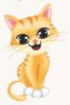

38 Birds can fly by using their _____.

✓ a) Wings

b) Feet

c) Beak

39 Which animal can hop?

a) Cat 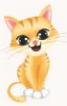

b) Dog 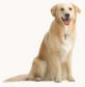

✓ c) Kangaroo 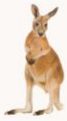

40 Who can fly in air?

✓ a) Crow 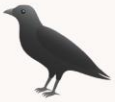

b) Buffalo 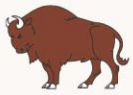

c) Fish 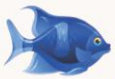

41 Which animal can crawl?

✓ a) Snake

b) Crow

c) Sparrow

42 Which animal can move by slithering?

a) Tortoise

b) Turtle

✓ c) Both

43 Who can run fast?

✓ a) Horse

b) Cow

c) Eagle

44 A _____ plant grows into a tree.

a) Old plant

✓ b) Young plant

c) None of them

45 Is there any air on the moon?

a) Yes

✓ b) No

46 A chick grows into _____.

a) Cock

✓ b) Chicken

c) Hen

47 A baby of hen is called _____.

✓ a) Chick

b) Cock

c) Chicken

48 When the egg hatches, the _____ comes out.

✓ a) Chick

b) Kitten

c) Mouse

49 A _____ starts its life from an egg.

✓ a) Caterpillar 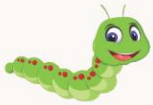

b) Ant 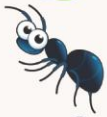

c) Bee 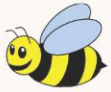

50 We eat vegetables, fruits and meet.

✓ a) True

b) False

51 The caterpillar changes into _____.

a) Flower 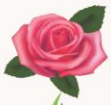

b) Plant 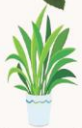

✓ c) Butterfly 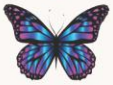

52 _____ start their life from seeds.

✓ a) Plants 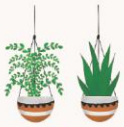

b) Animals 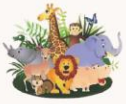

c) Birds 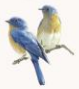

53 _____ grow into the soil.

a) Flowers 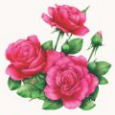

✓ b) Seeds 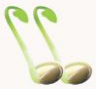

c) Leaves 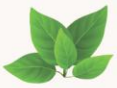

54 The feet of sparrow is called _____.

✓ a) Claws 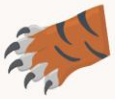

b) Foot 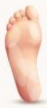

c) Finger 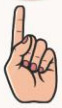

55 The parrot have _____ to fly.

a) Tale 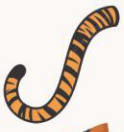

b) Claws 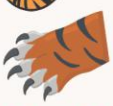

✓ c) Wings 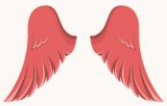

56 The sparrow have _____ to produce sounds.

✓ a) Beak 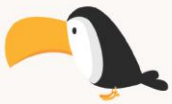

b) Claws 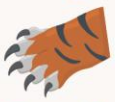

c) Wings 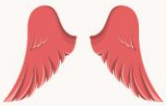

57 A _____ lives in the jungle.

a) Cat 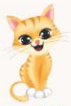

✓ b) Lion 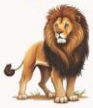

c) Horse 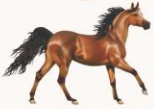

58 A lion house is called _____.

a) Mare

✓ b) Mane

59 Feet of loin is called _____.

✓ a) Clown

b) Claws

c) Both

60 Which one of the following is the heaviest animal?

a) Horse 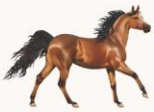

✓ b) Elephant 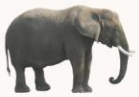

c) Cat 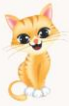

61 An elephant has a long _____.

a) Tail 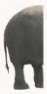

✓ b) Trunk 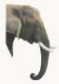

c) Legs 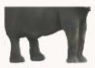

62 A bee is an _____.

a) Animal 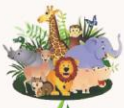

b) Plant 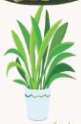

✓ c) Insect 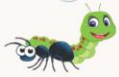

63 A bee has _____ antennae.

✓ a) 2

b) 3

c) 4

64 Elephant have two _____.

✓ a) Tusks

b) Tasks

c) Both

65 Rose is a _____.

a) Animal 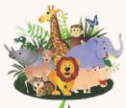

✓ b) Plant 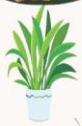

c) Insect 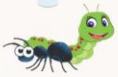

66 Ice is _____.

a) Liquid

✓ b) Solid

c) Gas

67 We feel soft and hard things with our _____.

✓ a) Hands 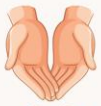

b) Feet 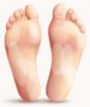

c) Hairs 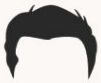

68 Roots, stems and leaves are three basic parts of a plant.

✓ a) True

b) False

69 The _____ keeps the plant straight.

✓ a) Stem 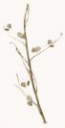

b) Leaves 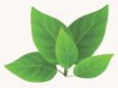

c) Roots 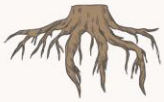

70 The leaf of plant is mostly _____ in colour.

a) Blue 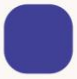

✓ b) Green 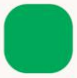

c) White 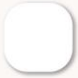

71 _____ grow under the ground.

a) Flower 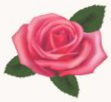

✓ b) Roots 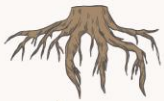

c) Stem 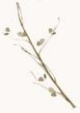

72 Roots absorb water from:

a) Stem 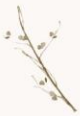

b) Seeds 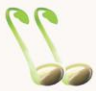

✓ c) Soil 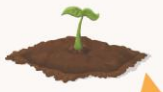

73 A camel has _____ on its back.

a) Bump

✓ b) Hump

c) Back bone

74 Which animal is small in size and can jump on trees?

a) Camel 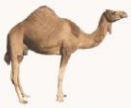

b) Elephant 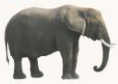

✓ c) Monkey 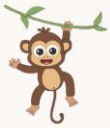

75 _____ animal has long neck and eats tree leaves.

a) Zebra 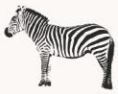

✓ b) Giraffe 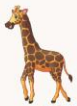

c) Lion 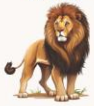

76 The animal who can store water in its hump is

a) Lion 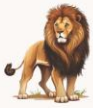

✓ b) Camel 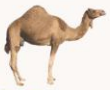

c) Monkey 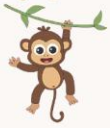

77 Metal has _____ appearance.

a) Dull

✓ b) Shiny

c) Both

78 Trunk of a tree has _____ surface.

a) Smooth

✓ b) Rough

c) Shiny

79 Loud sounds are unpleasant sounds.

✓ a) True

b) False

80 A dry sandy area of land is called_____.

a) Forest 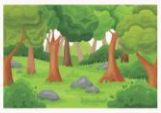

b) Mountain 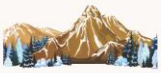

✓ c) Desert 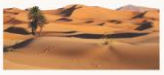

81 The area above the land is called:

✓ a) Mountains 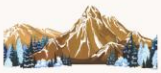

b) Trees 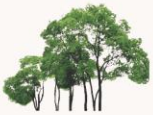

c) Ocean 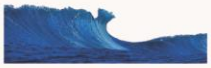

82 A large stream of water is called:

✓ a) River 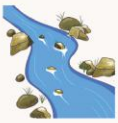

b) Ponds 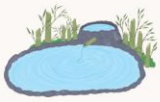

c) Ocean 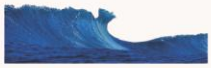

83 The water of an _____ is salty.

a) River 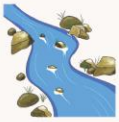

✓ b) Ocean 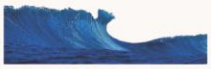

c) Pond 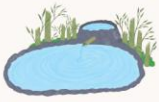

84 We must _____ water.

a) Waste

✓ b) Save

c) None

85 Which Season remains most in Oman?

✓ a) Summer

b) Winter

86 _____ is the cold season.

a) Summer

✓ b) Winter

c) Spring

87 Leaves of trees fall in _____ season.

a) Spring

✓ b) Autumn

c) Summer

88 Which of the following in not a living thing?

a) Plant 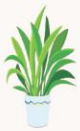

b) Animal 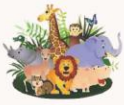

✓ c) Rock 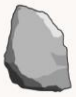

89 Three are three states of matter, solid, liquid and gas.

✓ a) True

b) False

90 What happens to ice when it gets warm?

✓ a) It turns into water (liquid)

b) It turns into air (gas)

c) It stays the same

91 What do we call the steam that comes from a hot kettle?

a) Solid

b) Liquid

✓ c) Gas

92 Which state of matter can flow and change shape easily?

a) Solid

✓ b) Liquid

c) Gas

93 Which of the following is primary source of light?

✓ a) Sun 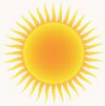

b) Candle 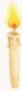

c) Mirror 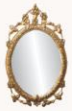

94 What is the name of gas that we use to breathe in?

✓ a) Oxygen

b) Carbon dioxide

c) Nitrogen

95 What is the biggest source of light in the sky during the day?

a) Moon 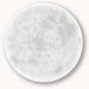

b) Stars 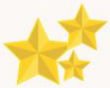

✓ c) Sun 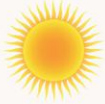

96 Which of these is a source of light in your house?

✓ a) Lamp 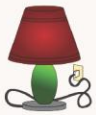

b) Chair 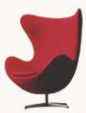

c) Pillow 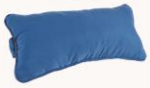

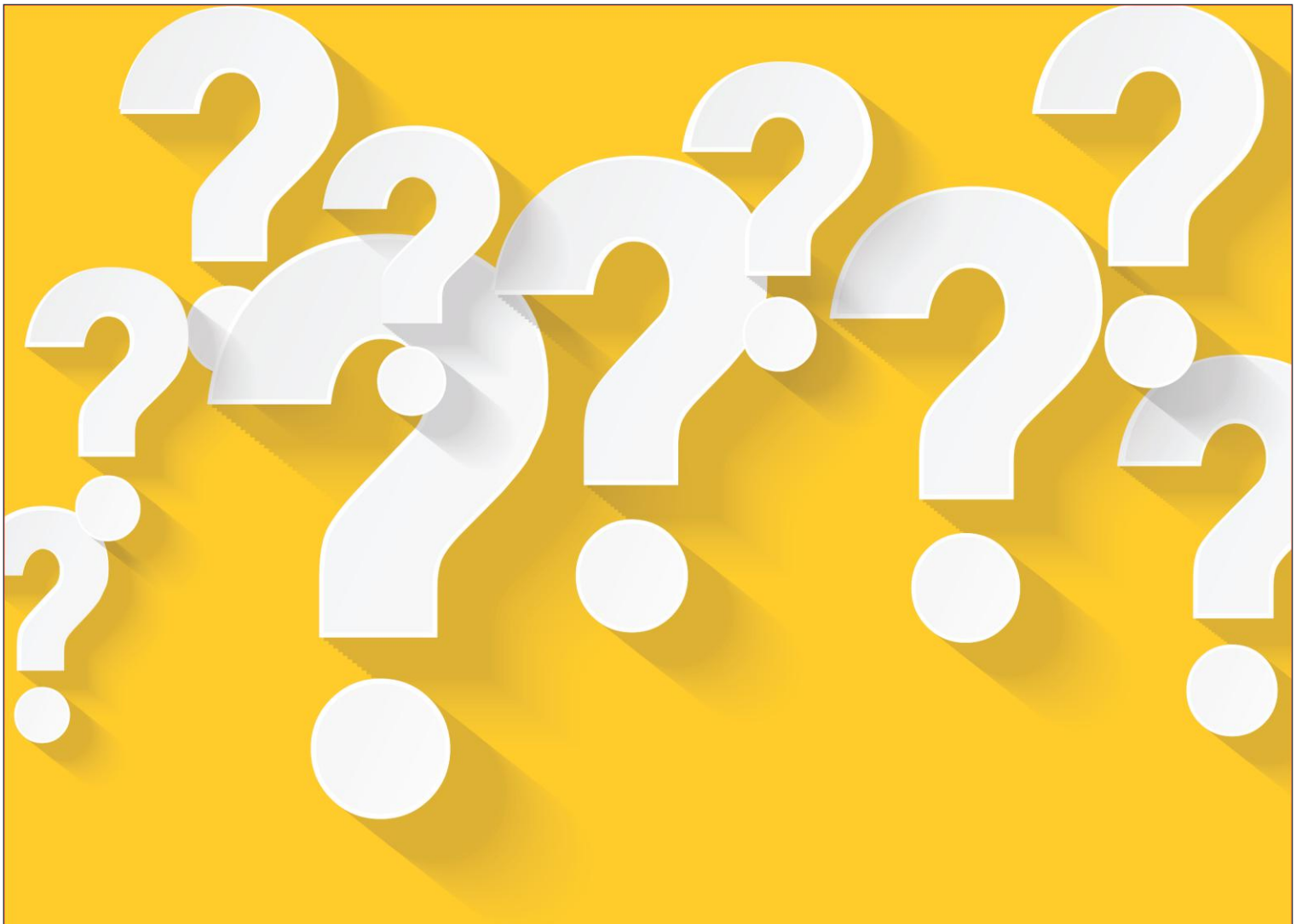

TSD: Office No. 304, Third Floor,
July Building, Dama Street, Seeb,
Muscat, Oman.
Contact No. +968 22093031
Official: +968 95243297
www.talentandskillsdevelopment.com